Function Transformation Sheet (Assign 1-7)

Graph of f is given, sketch the graph of the following equations.

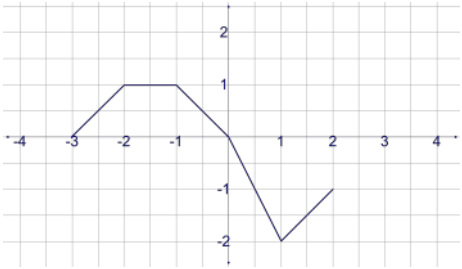

$f(x)$

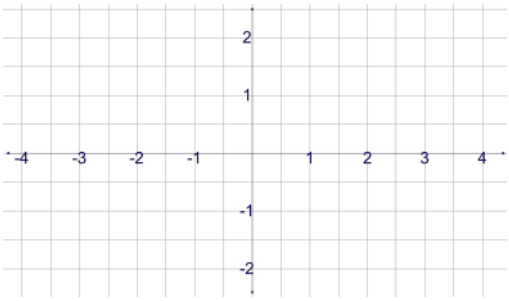

$f(x)-1$

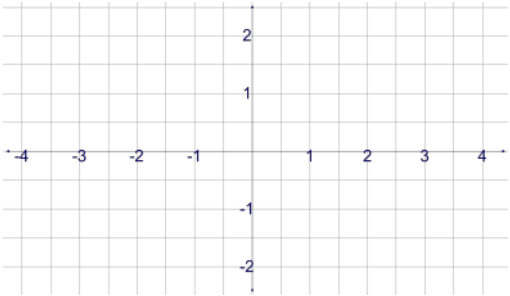

$|f(x)|+2$

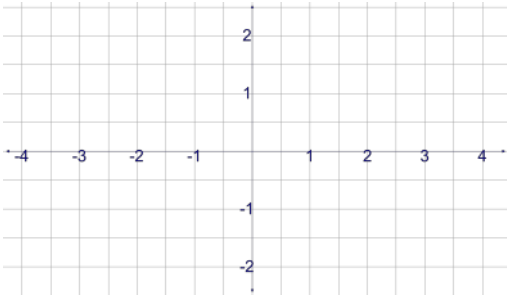

$f(|x|)$

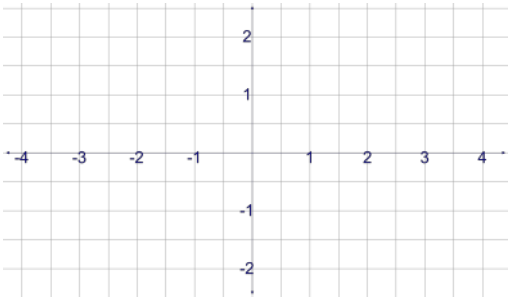

$\frac{f(x)}{2}$

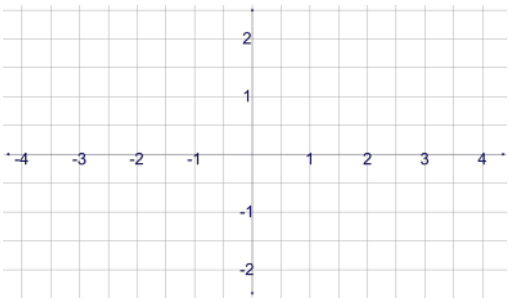

$-2f(x)$